Happy Wednesday Year One! ☺

As always, it is not necessary to print out all of these slides so please read them through carefully so you can decide exactly which are needed as a paper copy.

Thank you.

Session 3

OMS:

Place Value

1	3	5	8

Use two of the digit cards to make a number less than 30.

WALT: Represent numbers using objects and pictorial representations.

Let's recap.

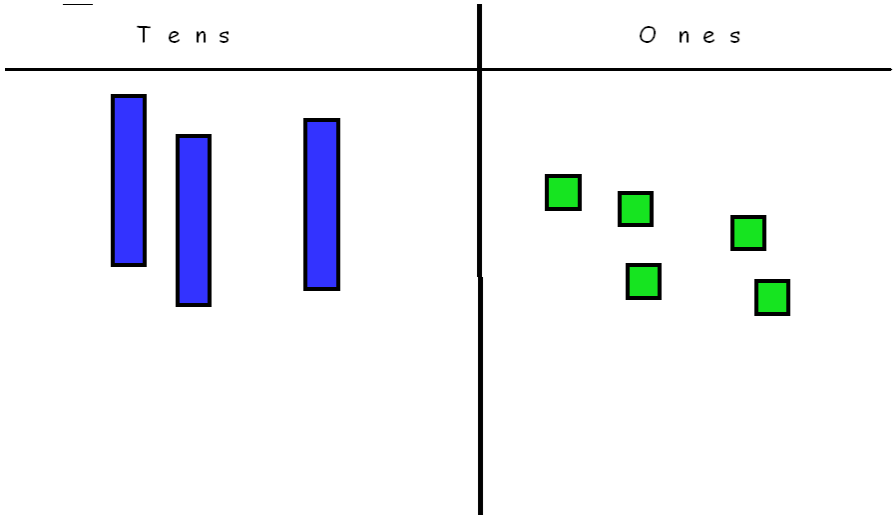

What is the number?

3 tens and 5 ones

30 + 5 = 35

Your turn!

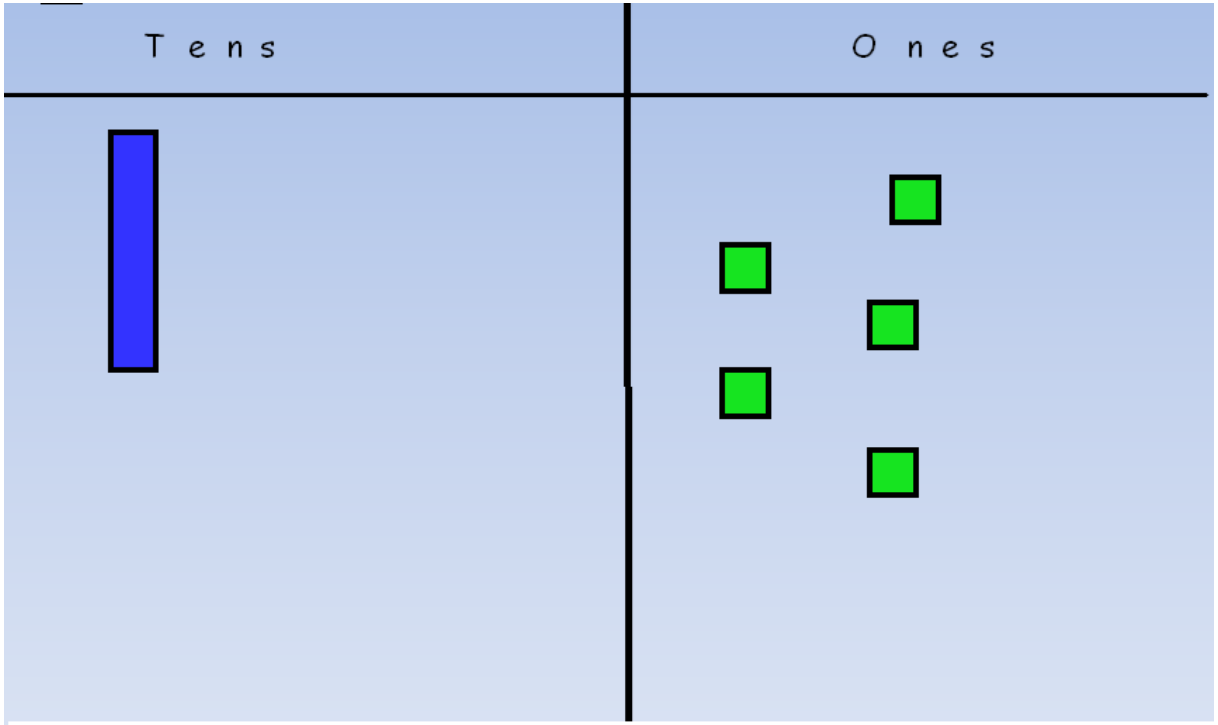

What is the number?

Your turn!

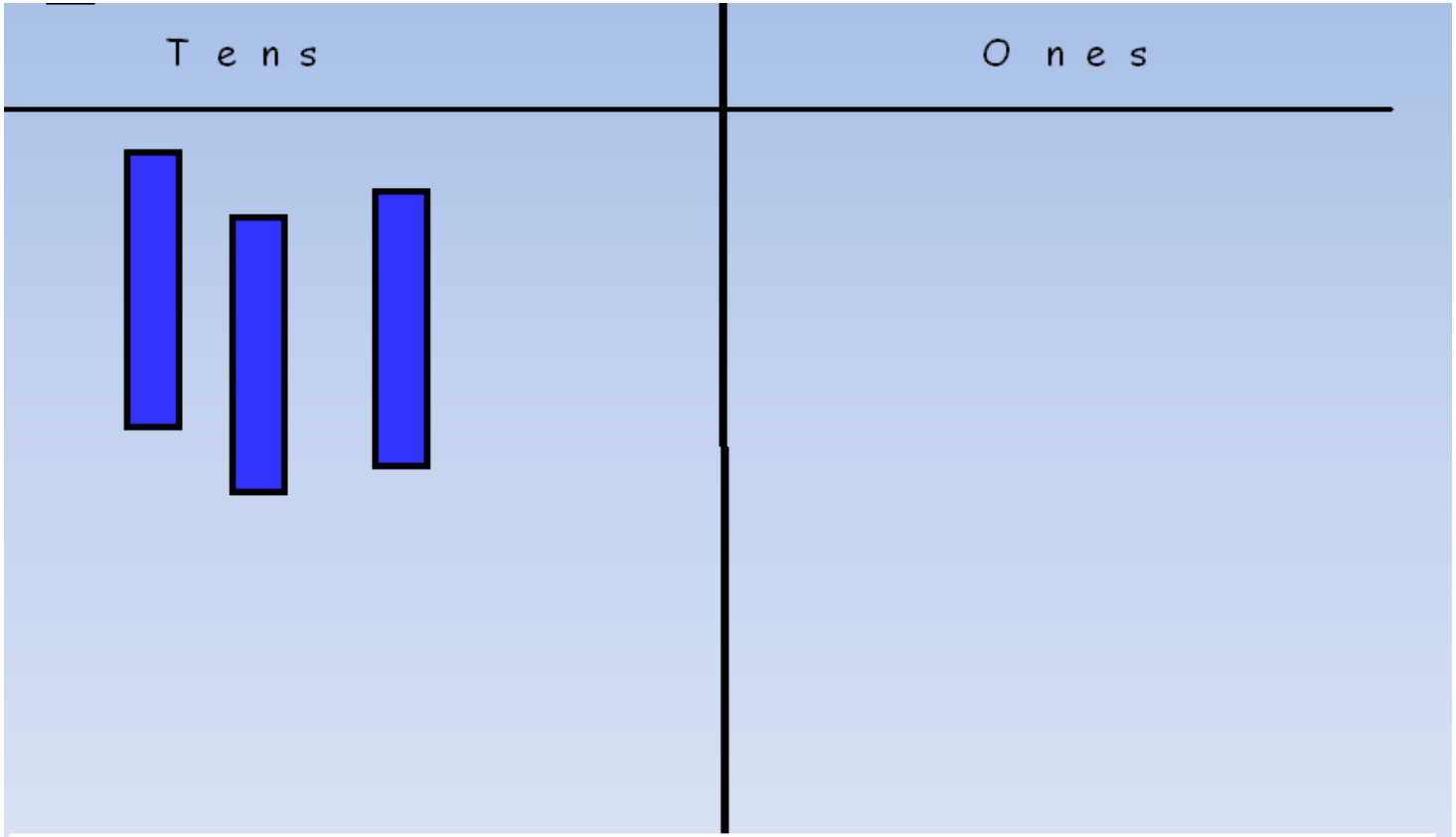

What is the number?

WALT: Represent numbers using objects and pictorial representations.

How Many Tens and Ones?

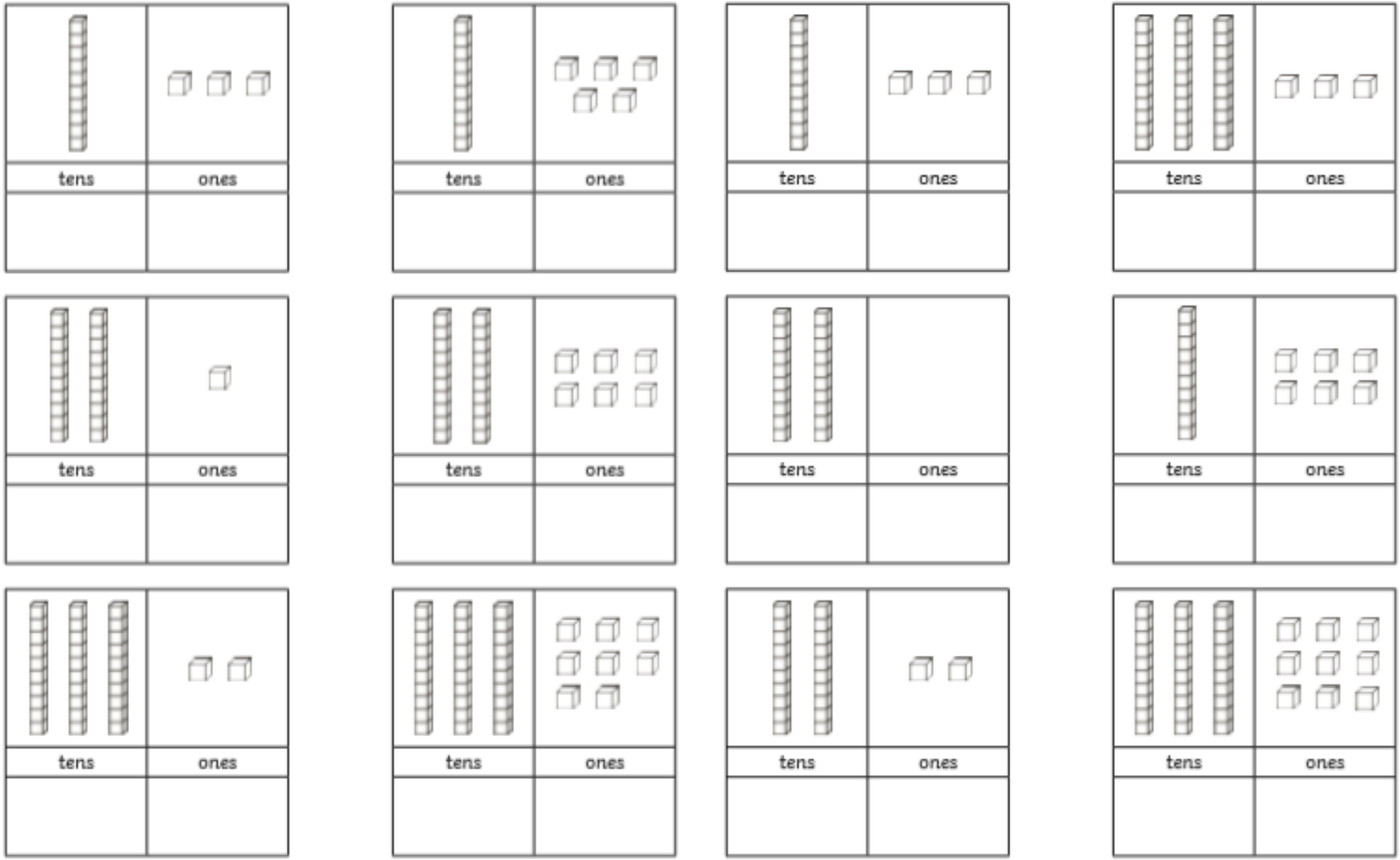

WALT: Represent numbers using objects and pictorial representations.

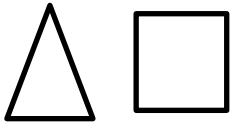

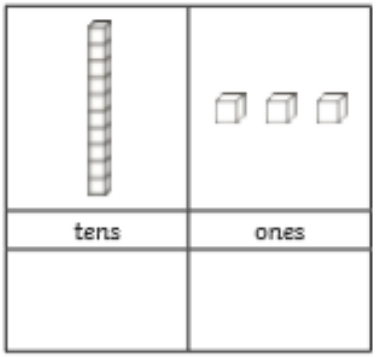

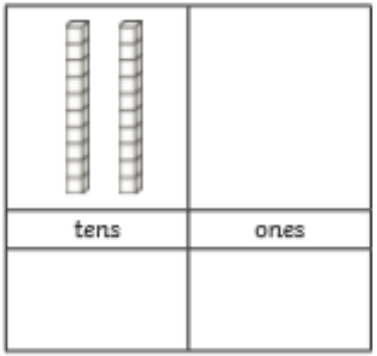

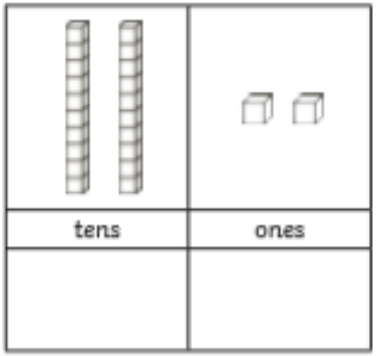

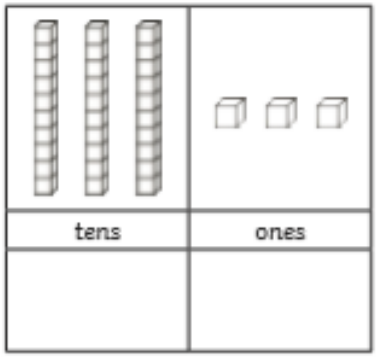

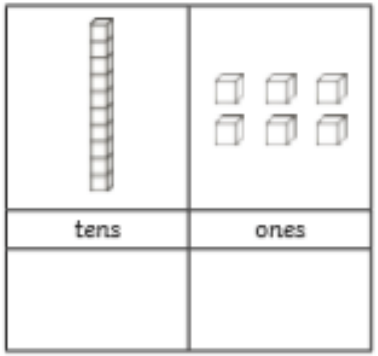

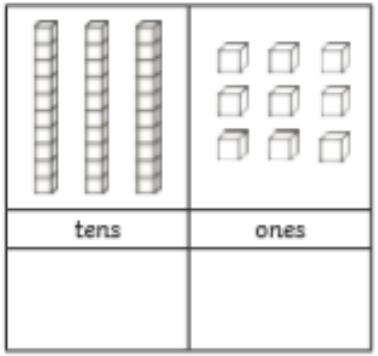

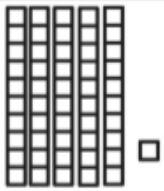

_____ tens _____ ones

_____ + _____ = _____

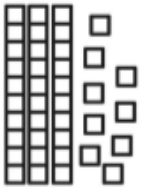

_____ tens _____ ones

_____ + _____ = _____

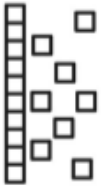

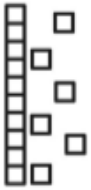

_____ tens _____ ones

_____ + _____ = _____

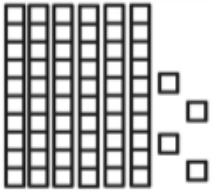

_____ tens _____ ones

_____ + _____ = _____

_____ tens _____ ones

_____ + _____ = _____

WALT: Represent numbers using objects and pictorial representations.

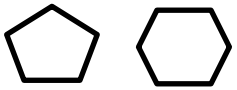

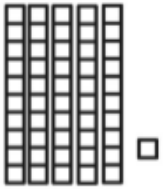

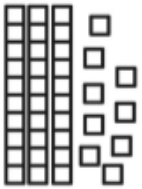

_____ tens _____ ones

_____ + _____ = _____

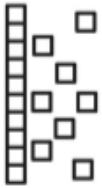

_____ tens _____ ones

_____ + _____ = _____

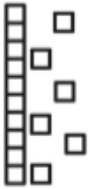

_____ tens _____ ones

_____ + _____ = _____

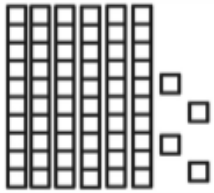

_____ tens _____ ones

_____ + _____ = _____

_____ tens _____ ones

_____ + _____ = _____

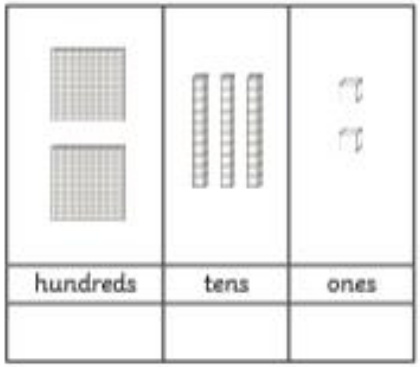

hundreds	tens	ones

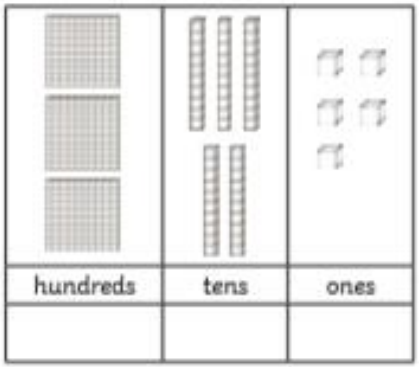

hundreds	tens	ones

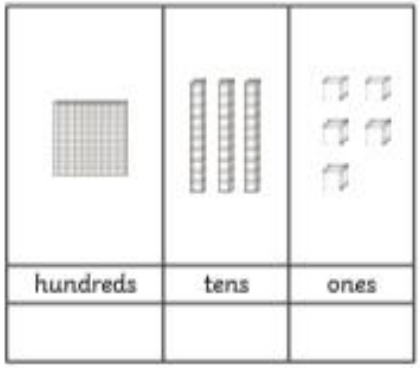

hundreds	tens	ones

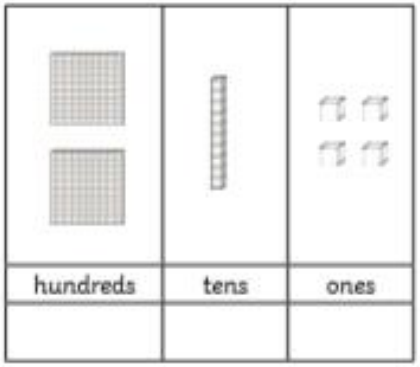

hundreds	tens	ones

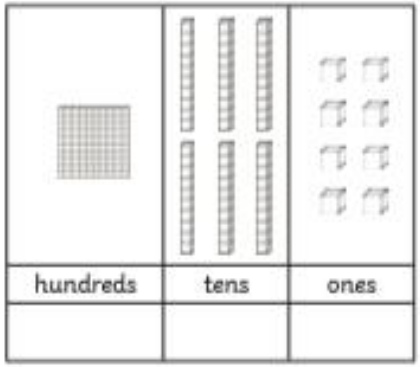

hundreds	tens	ones

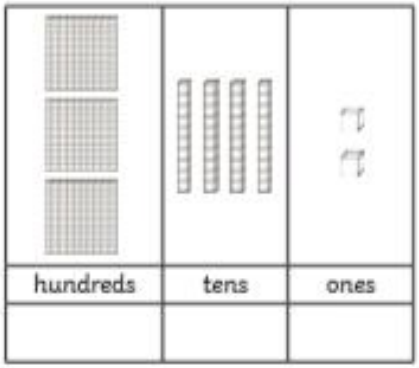

hundreds	tens	ones

Plenary:

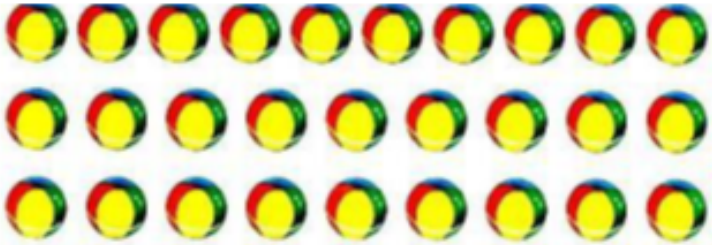

What's the problem?

Count the balls.

How many are there?

Write this number in digits and in words.

RISE